Colegio Jose M Balmaceda
CORMUN RANCAGUA

GUÍA DE TRABAJO EN CASA
MATEMÁTICAS

1.

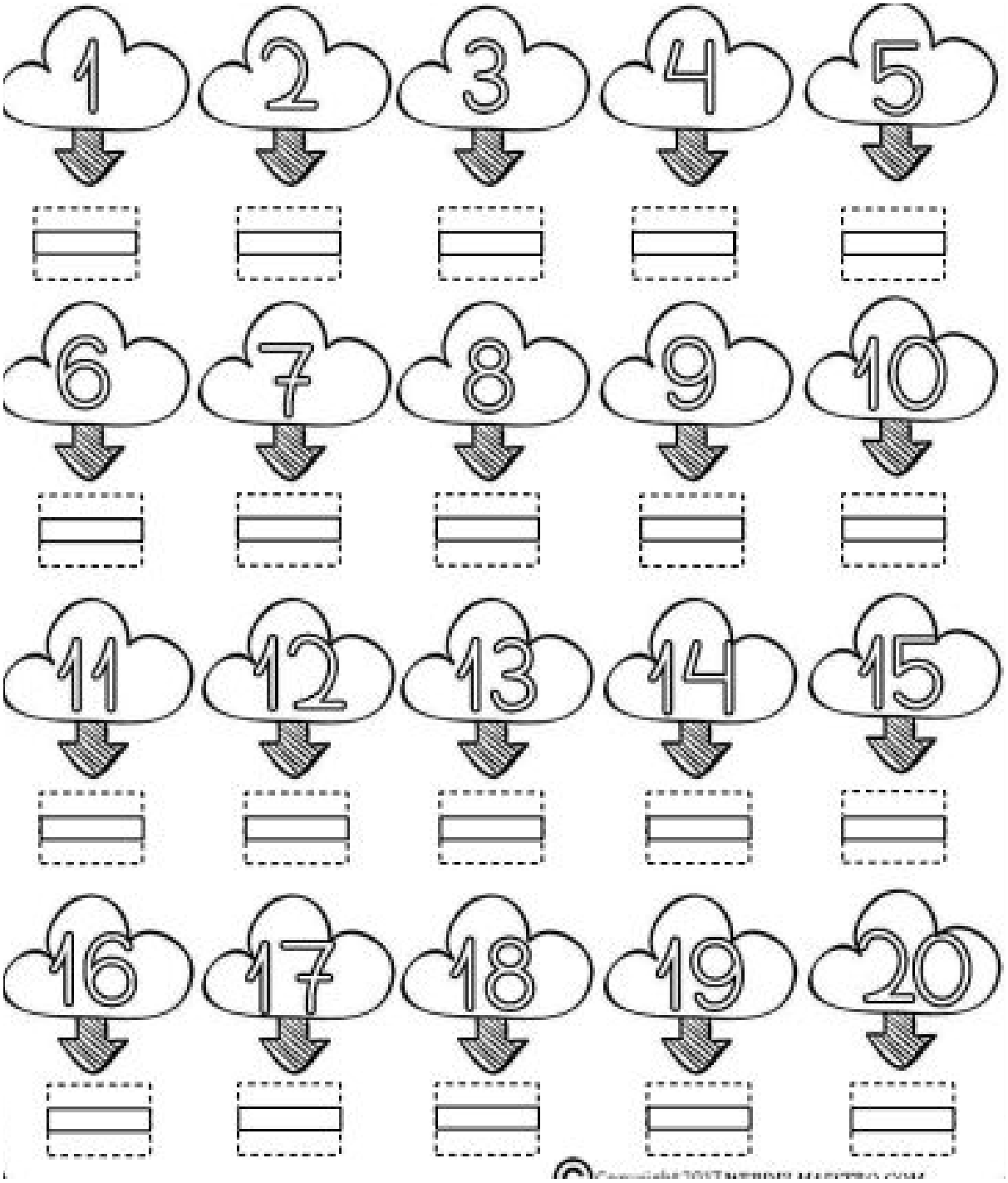

ESCRITURA DE NÚMEROS.
   - *Instrucciones: escriba los números en el espacio designado según corresponda.*

Colegio Jose M Balmaceda
CORMUN RANCAGUA

2.

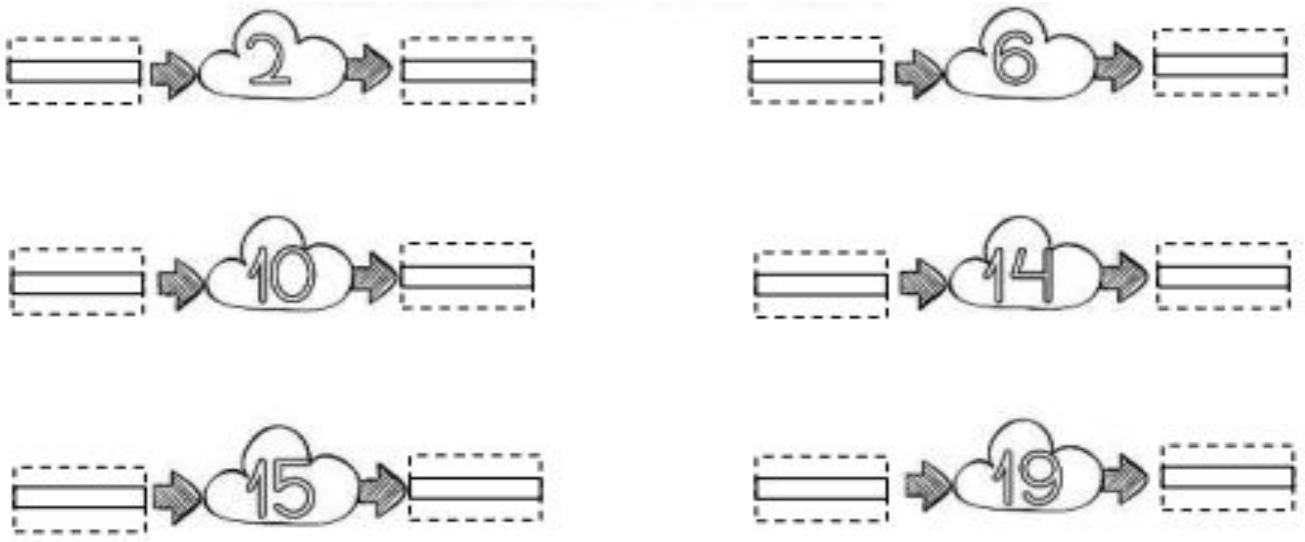

ANTERIOR Y POSTERIOR.
   - *Instrucciones: escriba el número **anterior y posterior** de cada caso.*

3.

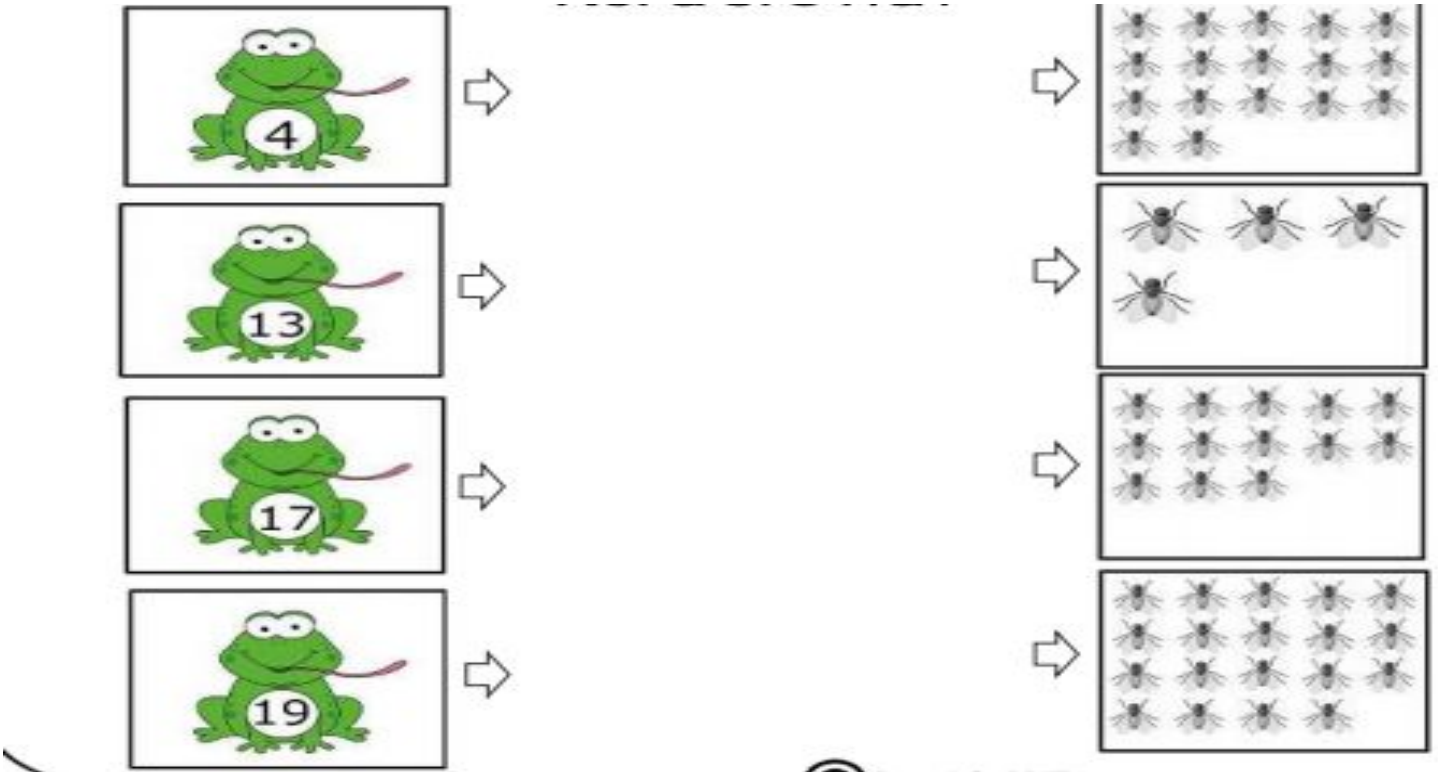

RELACIÓN DE CANTIDAD.
   - *Instrucciones: relacione cada número con la cantidad que se indica.*

4. **DICTADO DE NÚMEROS.**
   - *Instrucciones: cada apoderado deberá dictar los siguientes números que su hijo(a) deberá escribir a continuación.*

números→ seis, ocho, diez, doce, catorce, dos, nueve, once, trece, dieciseis, diecisiete, veinte.

Colegio Jose M Balmaceda
CORMUN RANCAGUA